Name: _____

Graphs worksheets

Show the graph that represents the picture.

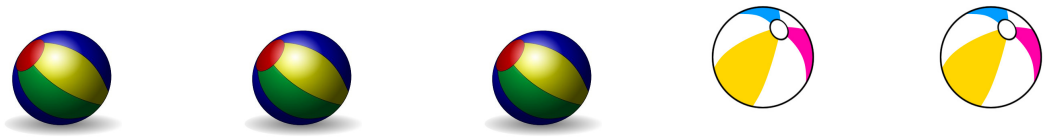

A

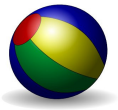	X	X	X
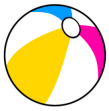	X	X	

B

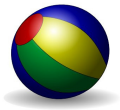	X	X	
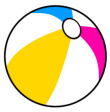	X	X	X