Name: _____

Math Worksheets

Subtraction Equations

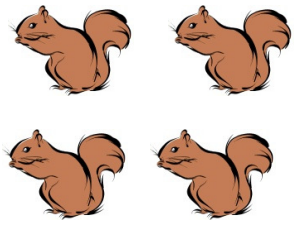

Look at the number of objects below and write the subtraction equation below it.

_____

-

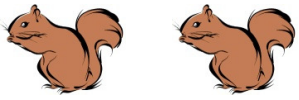

_____

=

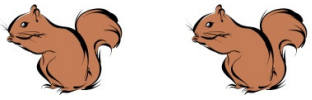

_____

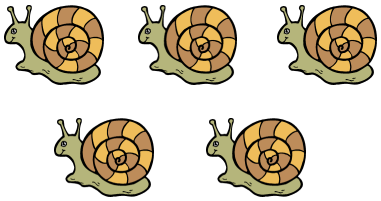

_____

-

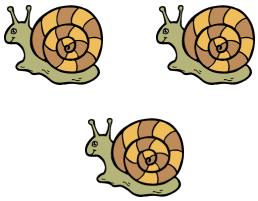

_____

=

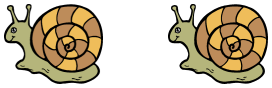

_____

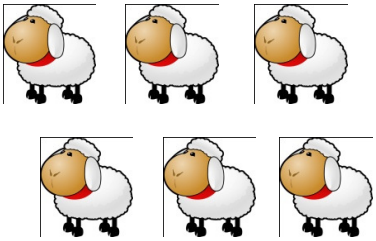

_____

-

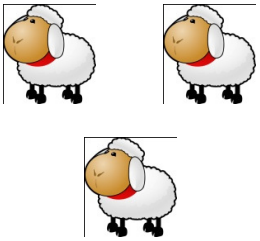

_____

=

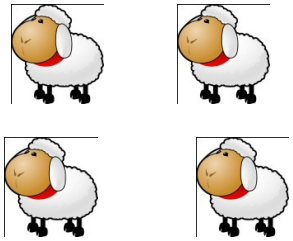

_____