Name: _____

Math Worksheets

Addition Equations

Look at the number of fruit in the story problems below and write the addition equation below it.

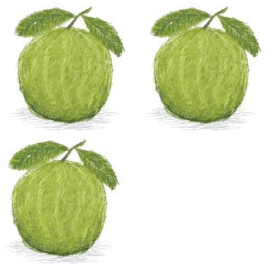

_____ + 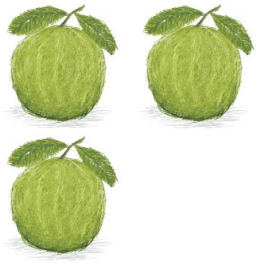 _____ = 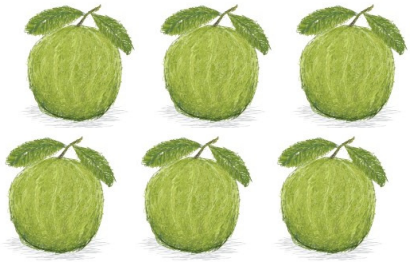 _____

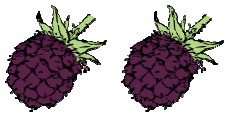

_____ + 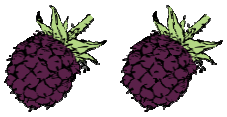 _____ = 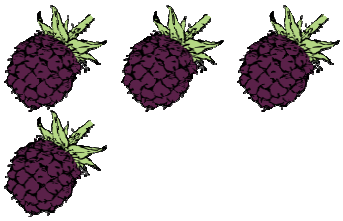 _____

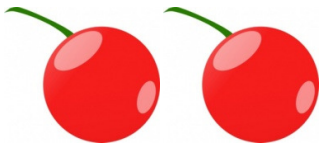

_____ + 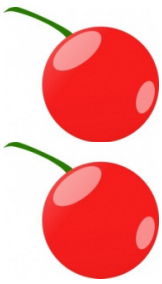 _____ = 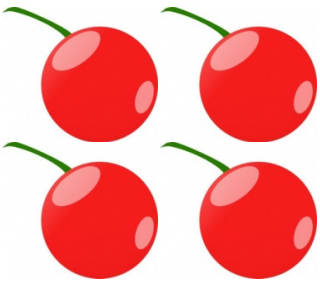 _____