Name: _____

Math Worksheets

Subtraction Equations

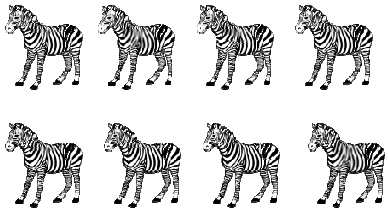

Look at the number of objects below and write the subtraction equation below it.

_____ - 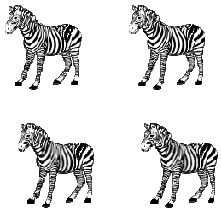 _____ = 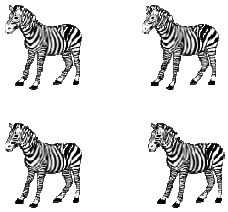

_____

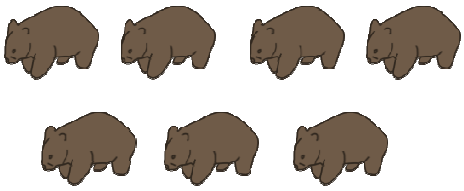

_____ - 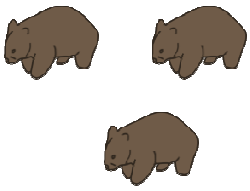 _____ = 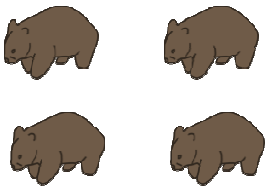

_____

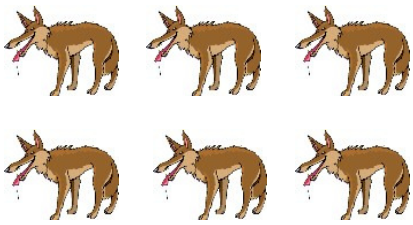

_____ - 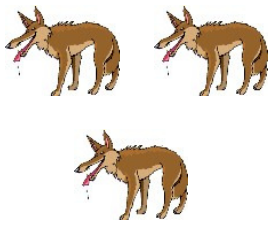 _____ = 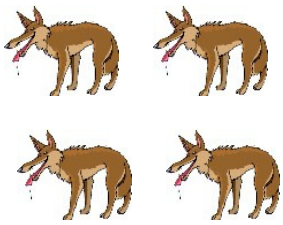

_____