नाम: _____

निम्नलिखित में उनके कितने चित्रों गिनती

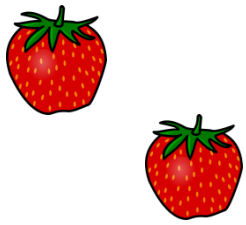

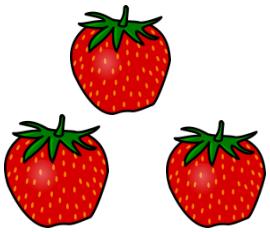

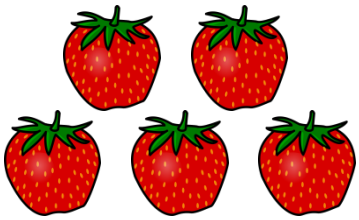

_____ + _____ = _____

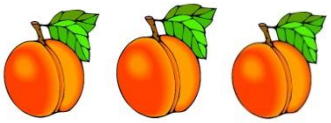

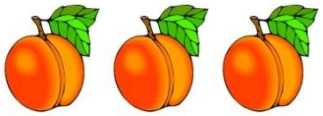

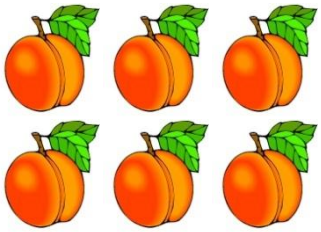

_____ + _____ = _____

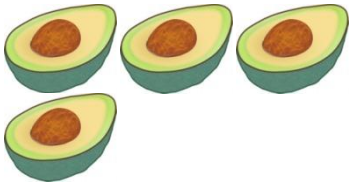

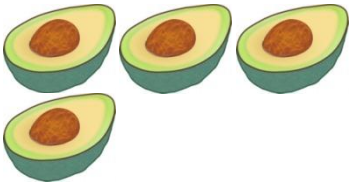

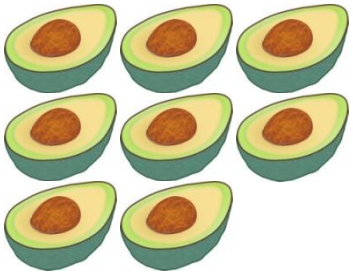

_____ + _____ = _____