नाम: _____

निम्नलिखित में उनके कितने चित्रों गिनती

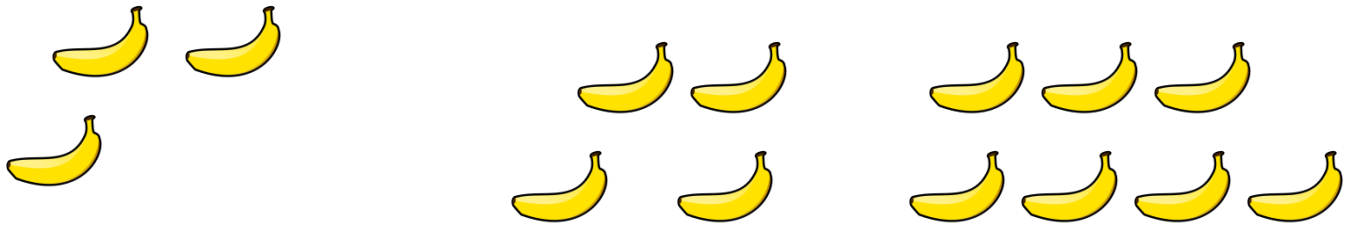

_____ + _____ = _____

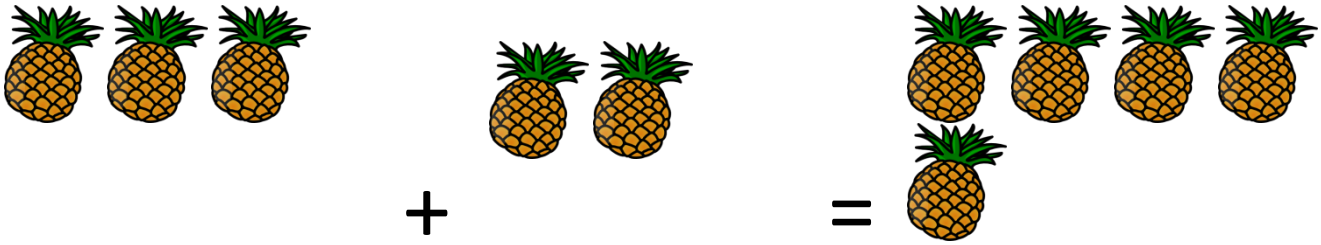

_____ + _____ = _____

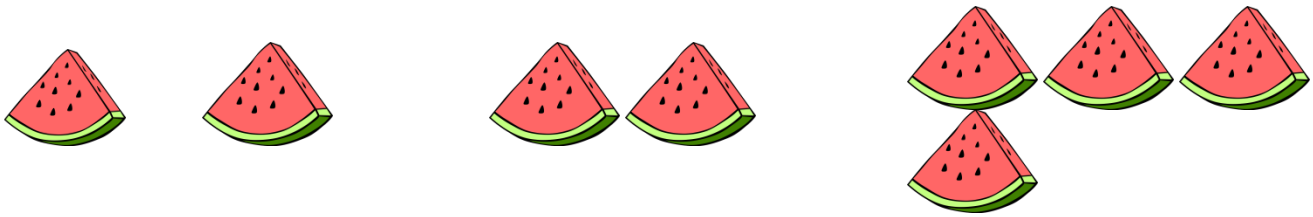

_____ + _____ = _____