नाम: _____

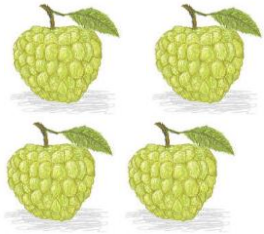

निम्नलिखित में उनके कितने चित्रों गिनती

_____ + 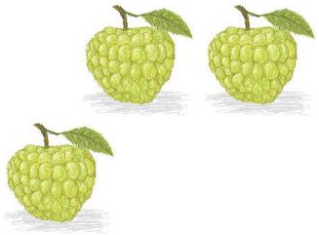 _____ = 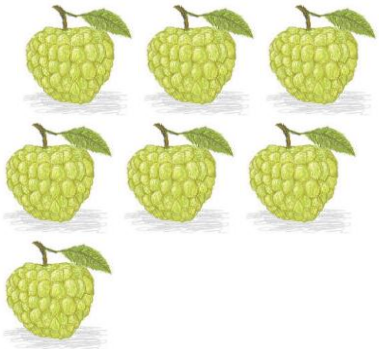

_____

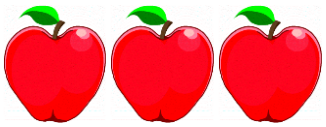

_____ + 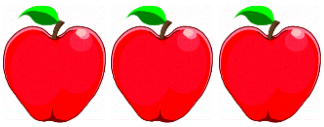 _____ = 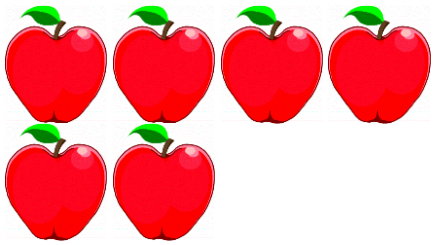

_____

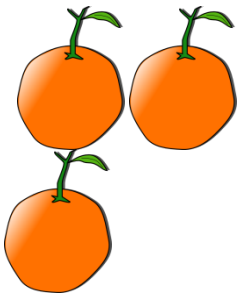

_____ + 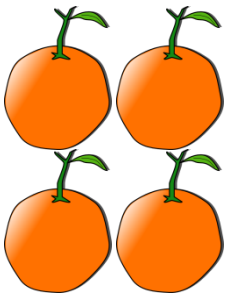 _____ = 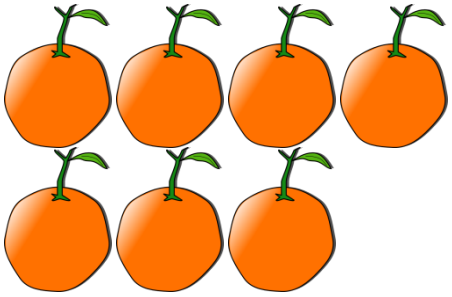

_____