नाम: _____

निम्नलिखित में उनके कितने चित्रों गिनती

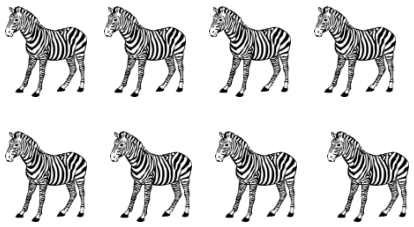

\- _____

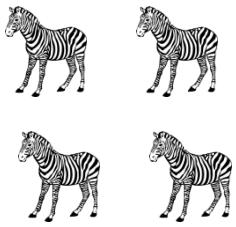

= _____

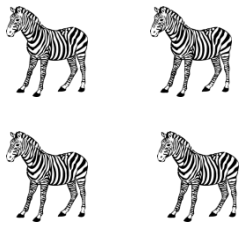

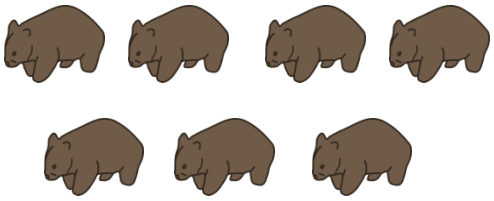

\- _____

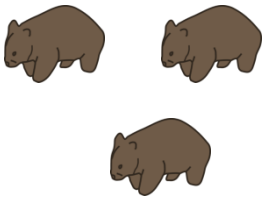

= _____

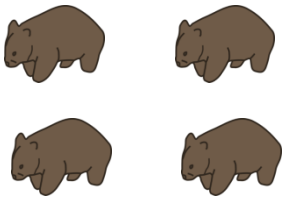

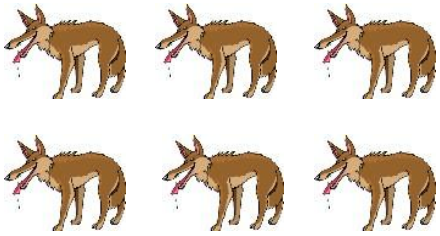

\- _____

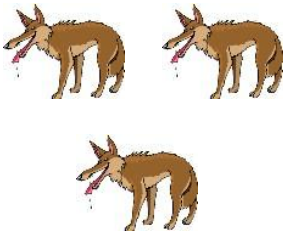

= _____

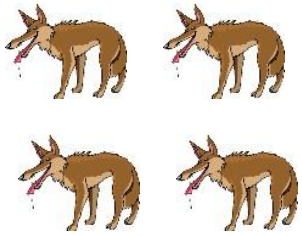